Uhren erstellen

Name:

Zeichne den Stunden- und den Minutenzeiger auf die Uhr, sodass er die angezeigte Zeit darstellt.

1) 3:44

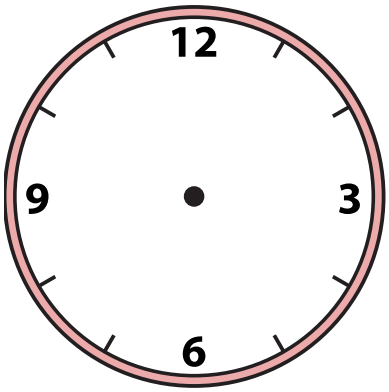

2) 9:19

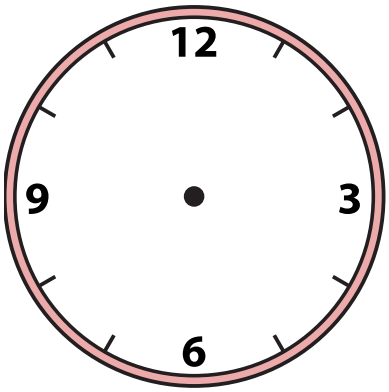

3) 9:51

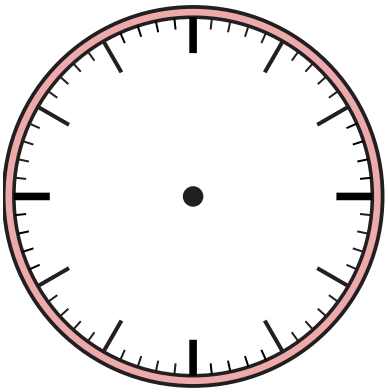

4) 6:42

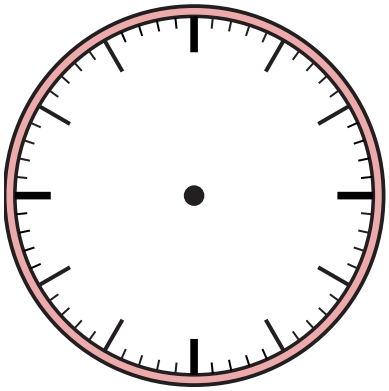

5)

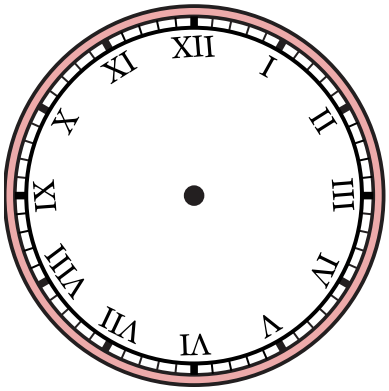

11:38

6)

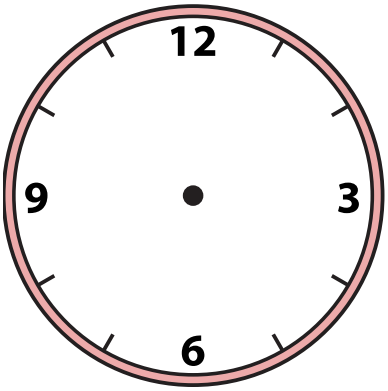

12:40

7) 4:40

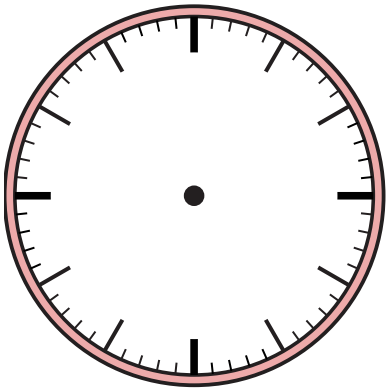

8) 5:36

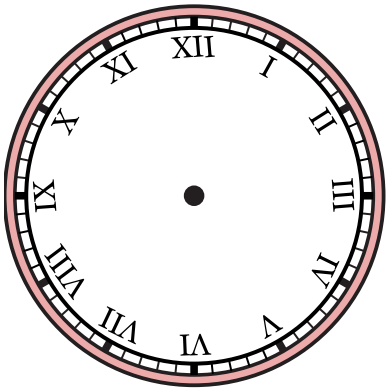

9) 6:00

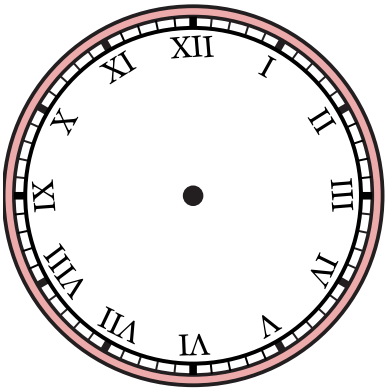

Uhren erstellen

Name: **Lösungsschlüssel**

Zeichne den Stunden- und den Minutenzeiger auf die Uhr, sodass er die angezeigte Zeit darstellt.

1) 3:44

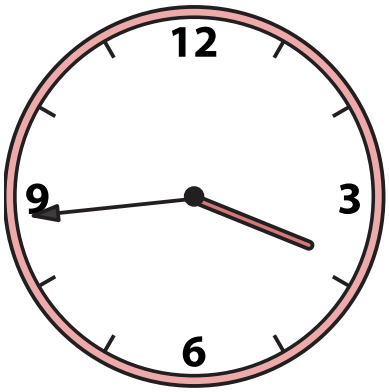

2) 9:19

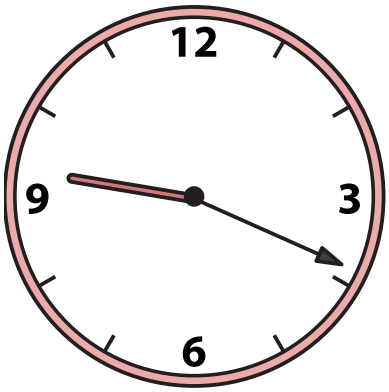

3) 9:51

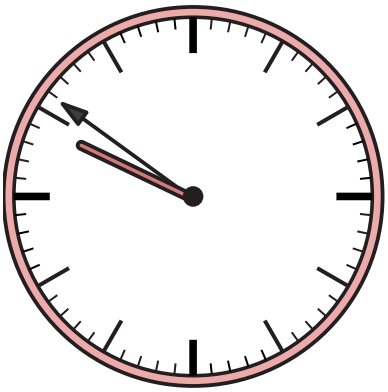

4) 6:42

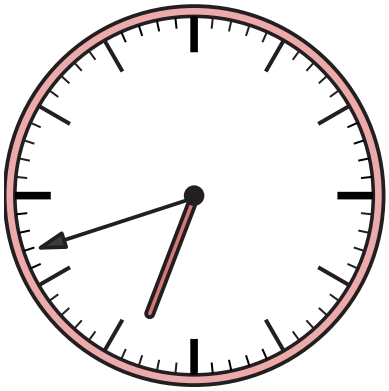

5)

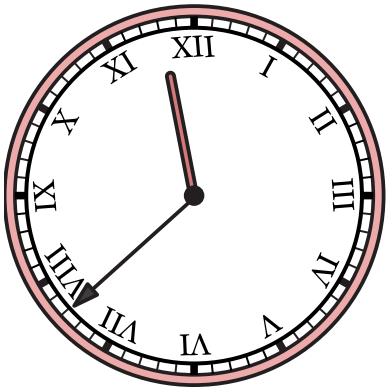

11:38

6)

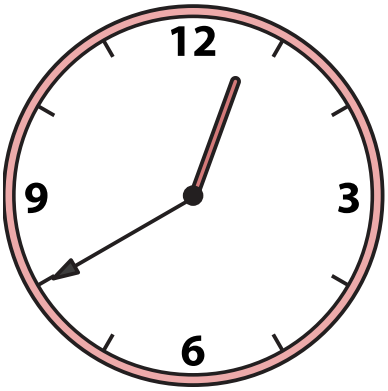

12:40

7) 4:40

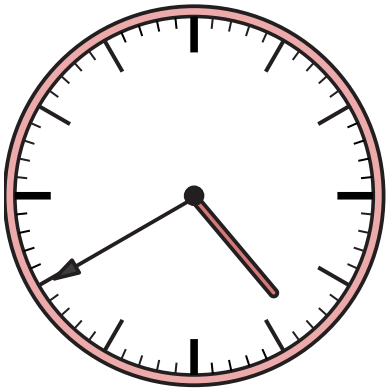

8) 5:36

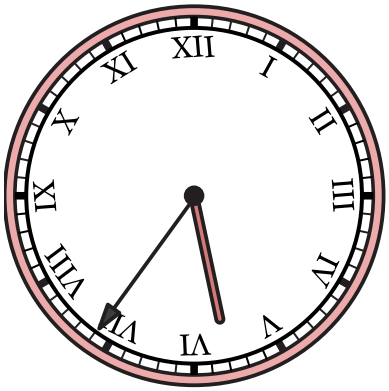

9) 6:00

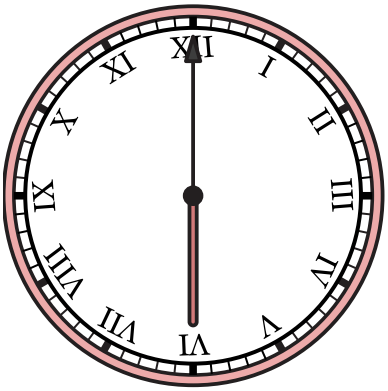