Uhren erstellen

Name:

Zeichne den Stunden- und den Minutenzeiger auf die Uhr, sodass er die angezeigte Zeit darstellt.

1) 4:00

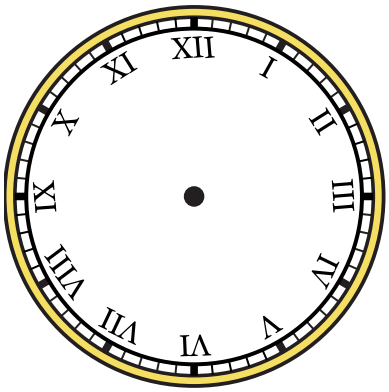

2) 1:30

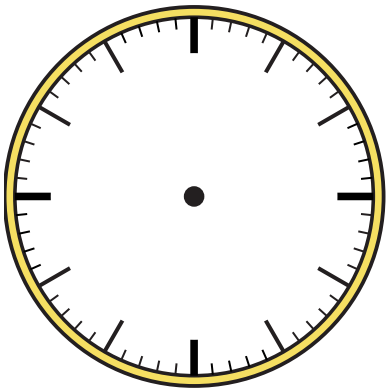

3)

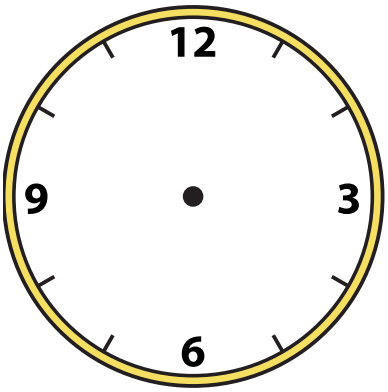

12:15

4) 3:30

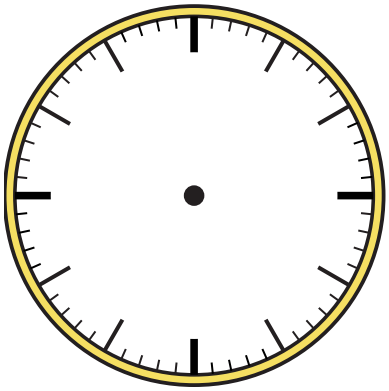

5) 1:45

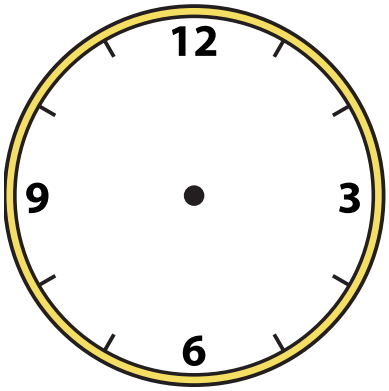

6) 6:45

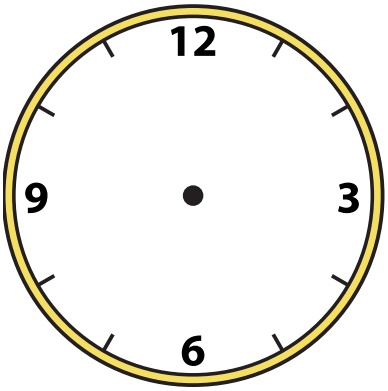

7) 7:00

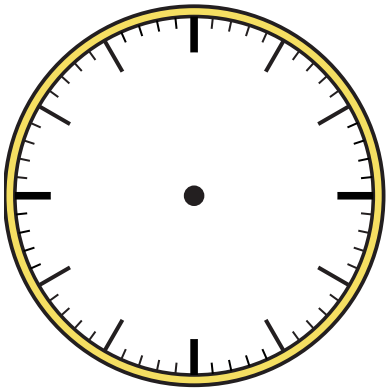

8) 8:15

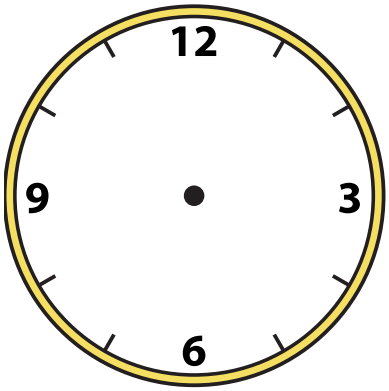

9) 9:00

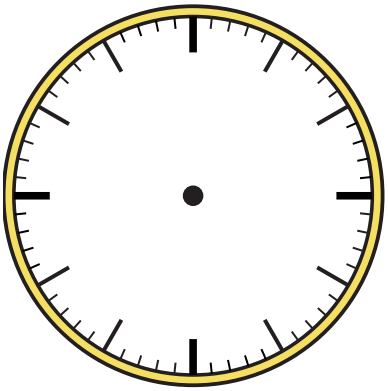

Uhren erstellen

Name: **Lösungsschlüssel**

Zeichne den Stunden- und den Minutenzeiger auf die Uhr, sodass er die angezeigte Zeit darstellt.

1) 4:00

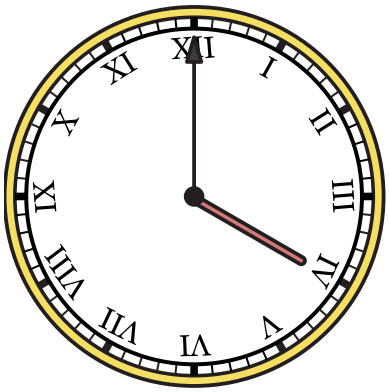

2) 1:30

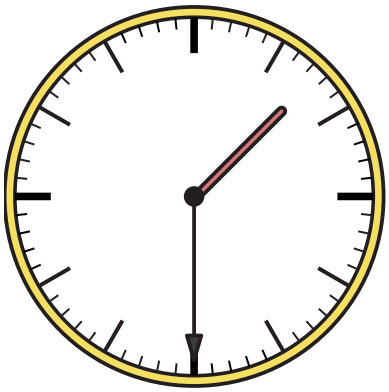

3)

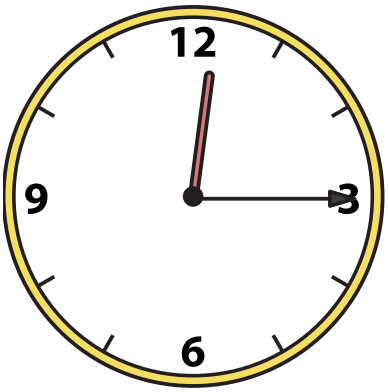

12:15

4) 3:30

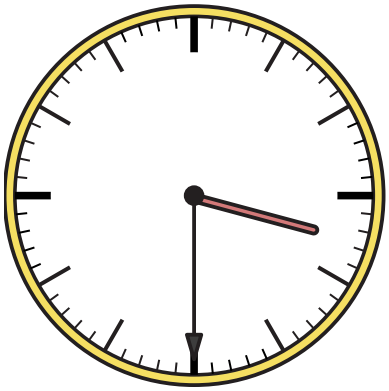

5) 1:45

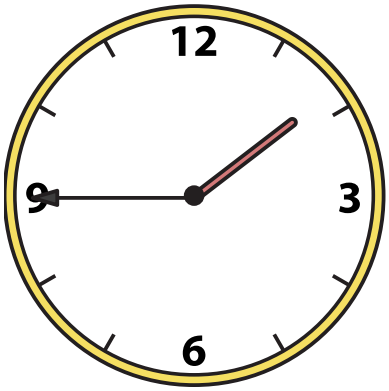

6) 6:45

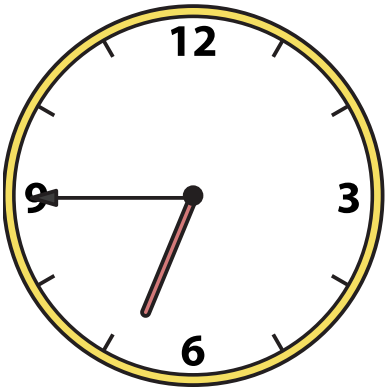

7) 7:00

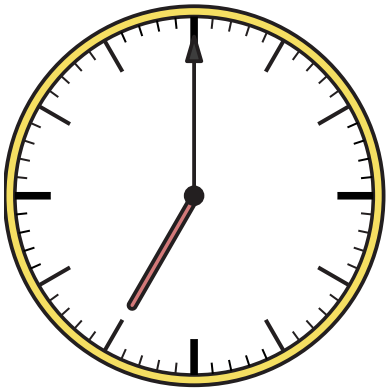

8) 8:15

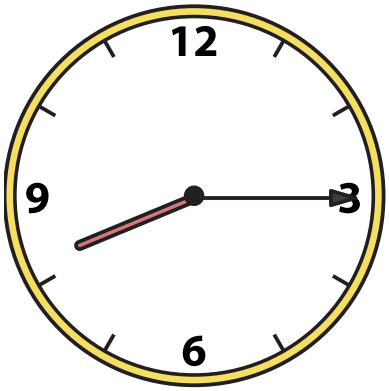

9) 9:00

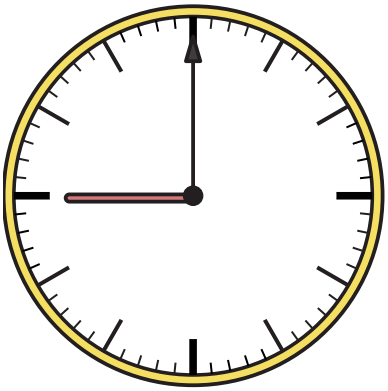

1-9	89	78	67	56	44	33	22	11	0