Uhren erstellen

Name:

Zeichne den Stunden- und den Minutenzeiger auf die Uhr, sodass er die angezeigte Zeit darstellt.

1)

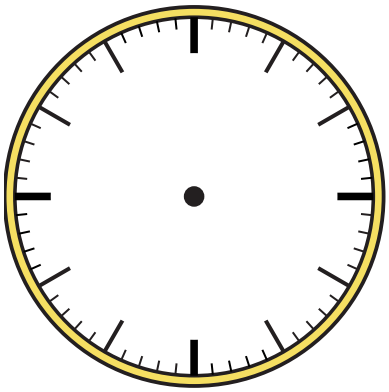

10:45

2)

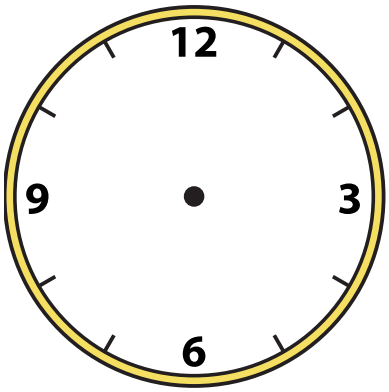

11:15

3)

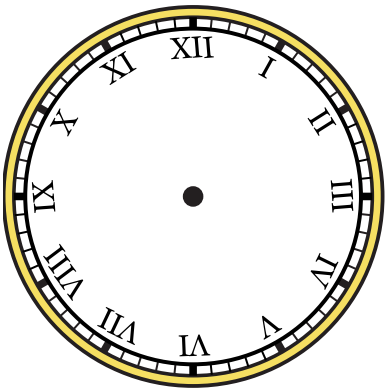

10:30

4)

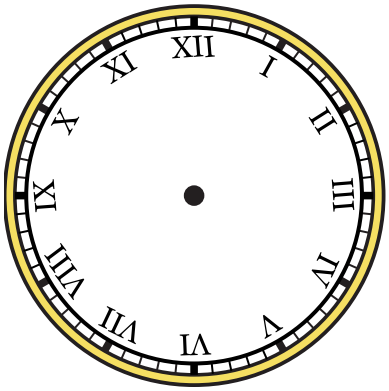

12:30

5) 7:15

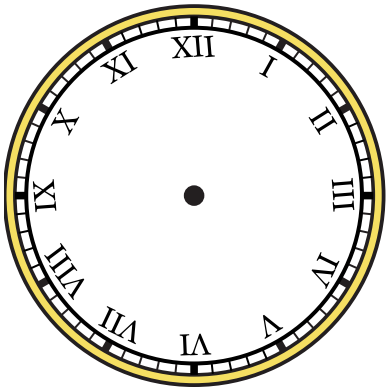

6) 6:00

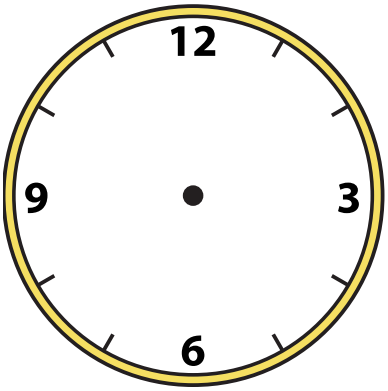

7)

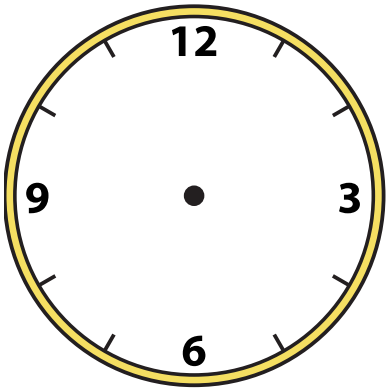

11:30

8) 3:00

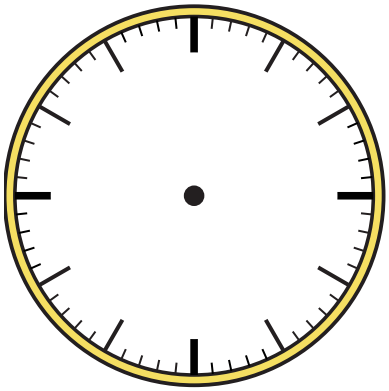

9)

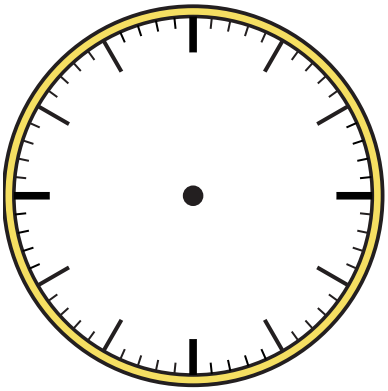

11:45

Uhren erstellen

Name: **Lösungsschlüssel**

Zeichne den Stunden- und den Minutenzeiger auf die Uhr, sodass er die angezeigte Zeit darstellt.

1)

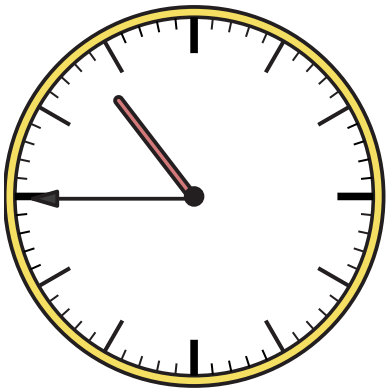

10:45

2)

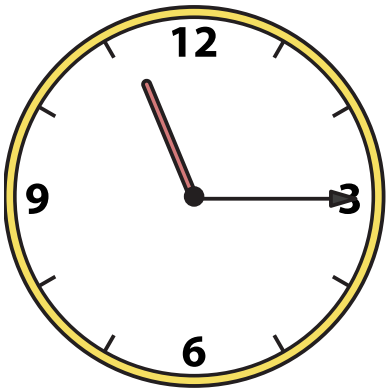

11:15

3)

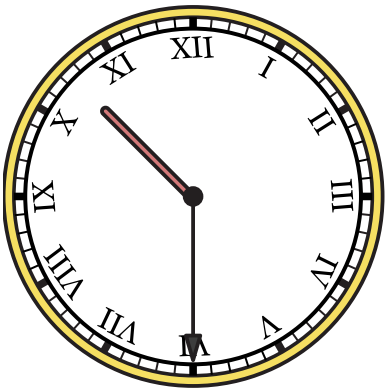

10:30

4)

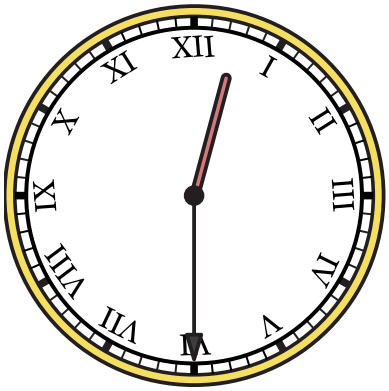

12:30

5) 7:15

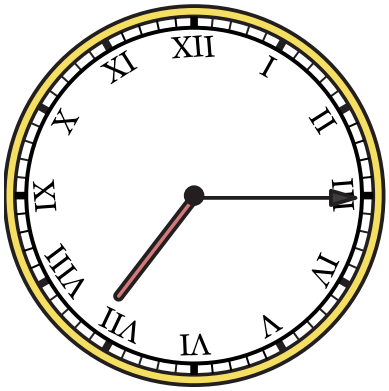

6) 6:00

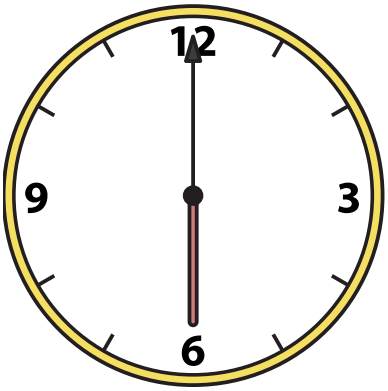

7)

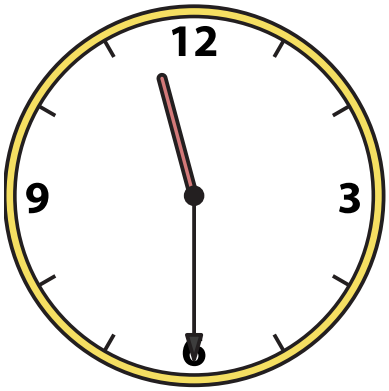

11:30

8) 3:00

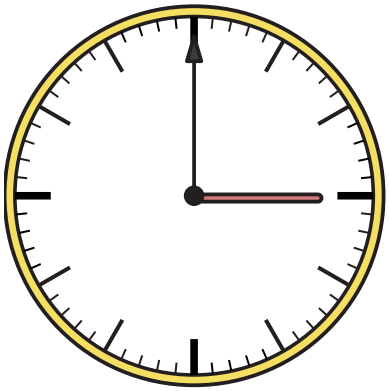

9)

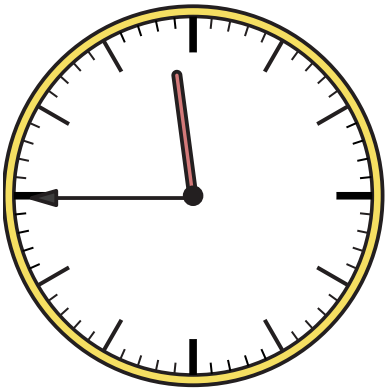

11:45

1-9	89	78	67	56	44	33	22	11	0