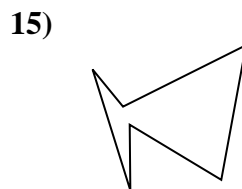
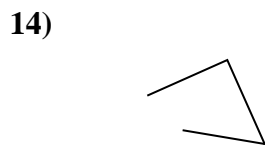

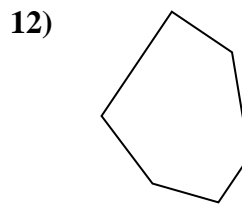
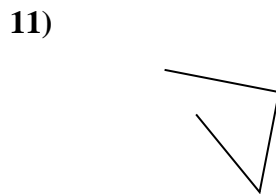
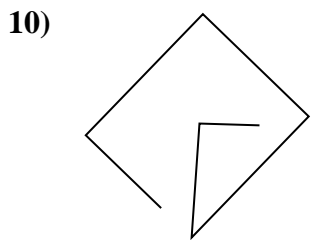
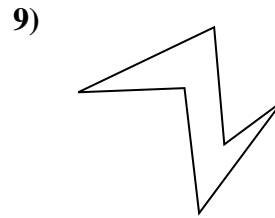
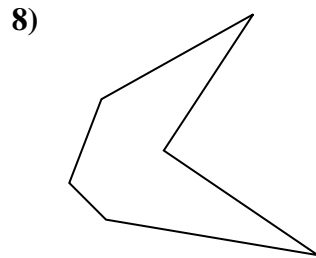
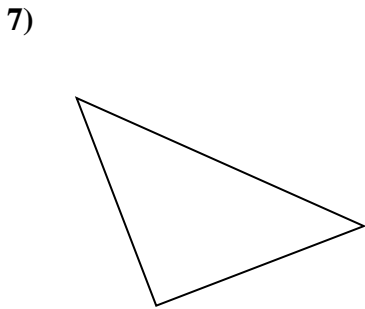
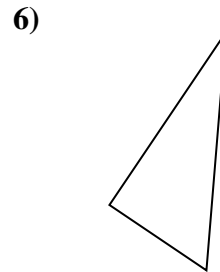
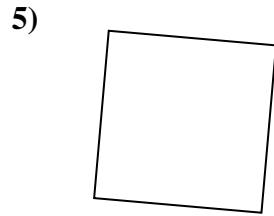

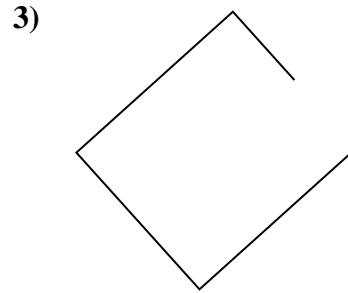
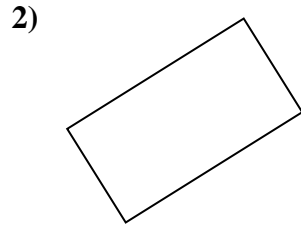
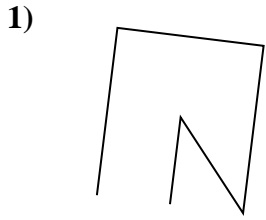




Stelle fest, was die gezeigten Formen sind: Dreieck, Quadrat, Rechteck, Sechseck oder eine andere Figur.

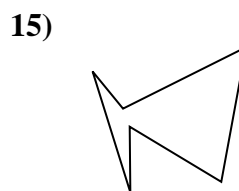
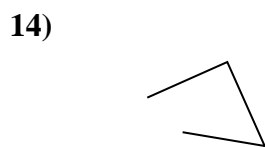

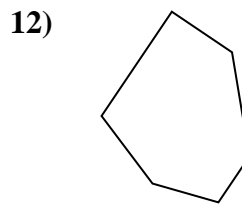
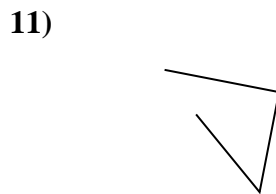
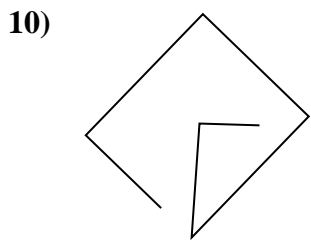
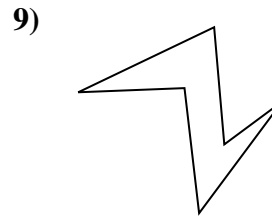
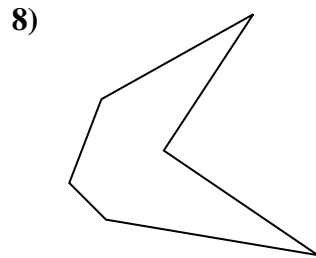
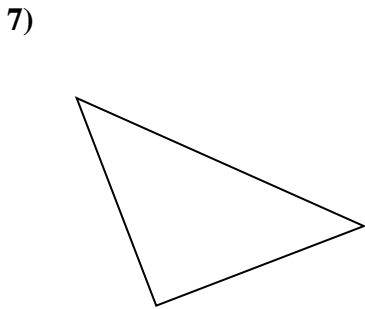
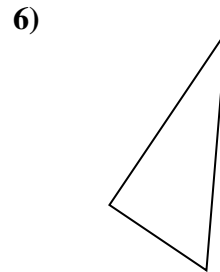
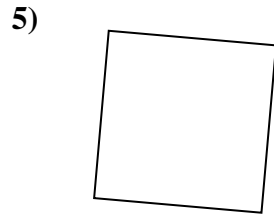

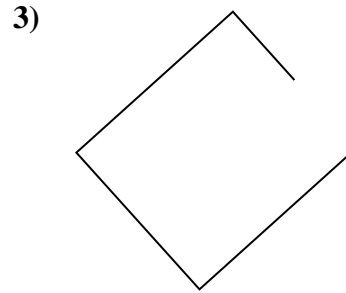
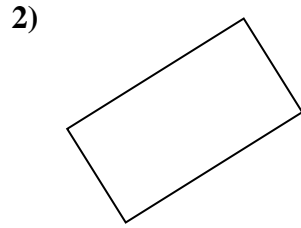
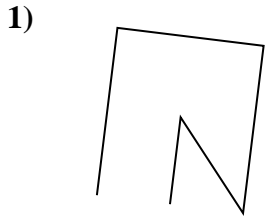
Antworten



- 1. _____
- 2. _____
- 3. _____
- 4. _____
- 5. _____
- 6. _____
- 7. _____
- 8. _____
- 9. _____
- 10. _____
- 11. _____
- 12. _____
- 13. _____
- 14. _____
- 15. _____



Stelle fest, was die gezeigten Formen sind: Dreieck, Quadrat, Rechteck, Sechseck oder eine andere Figur.



Antworten

1. andere

2. rectangle

3. andere

4. rectangle

5. square

6. triangle

7. triangle

8. Sechseck

9. Sechseck

10. andere

11. andere

12. Sechseck

13. rectangle

14. andere

15. Sechseck