Identifizieren von geteilten Formen

Name:

Stelle fest, welche Auswahlen die gleichen sind, damit die gezeigten geteilten Formen den gleichen Anteil haben. Wenn es keine gibt, schreibe 'keine'.

1) A. 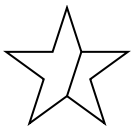 B. 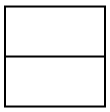 C. 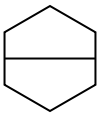 D. 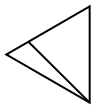

2) A. 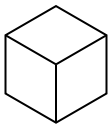 B. 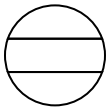 C. 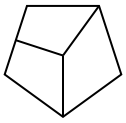 D. 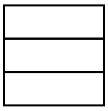

3) A. 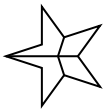 B. 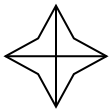 C. 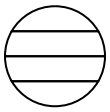 D. 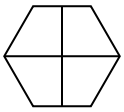

4) A. 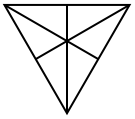 B. 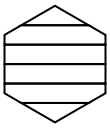 C. 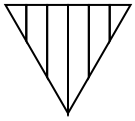 D. 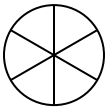

5) A. 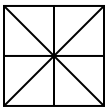 B. 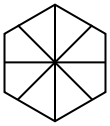 C. 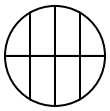 D. 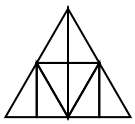

6) A. 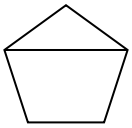 B. 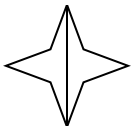 C. 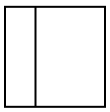 D. 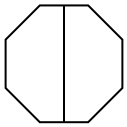

7) A. 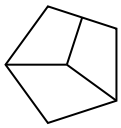 B. 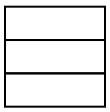 C. 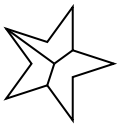 D. 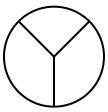

8) A. 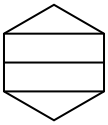 B. 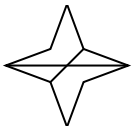 C. 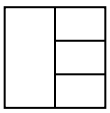 D. 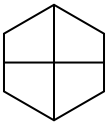

Antworten

1. _____
2. _____
3. _____
4. _____
5. _____
6. _____
7. _____
8. _____

1-8	88	75	63	50	38	25	13	0

Identifizieren von geteilten Formen

Name: **Lösungsschlüssel**

Stelle fest, welche Auswahlen die gleichen sind, damit die gezeigten geteilten Formen den gleichen Anteil haben. Wenn es keine gibt, schreibe 'keine'.

1) A. 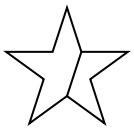 B. 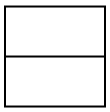 C. 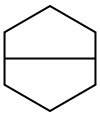 D. 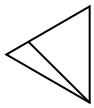

2) A. 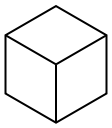 B. 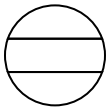 C. 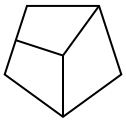 D. 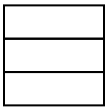

3) A. 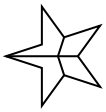 B. 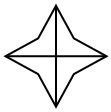 C. 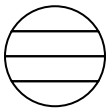 D. 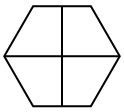

4) A. 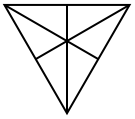 B. 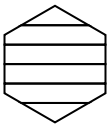 C. 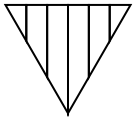 D. 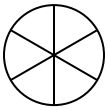

5) A. 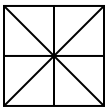 B. 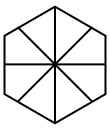 C. 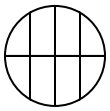 D. 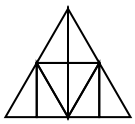

6) A. 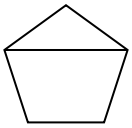 B. 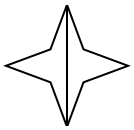 C. 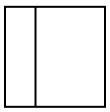 D. 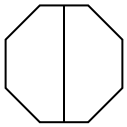

7) A. 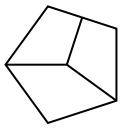 B. 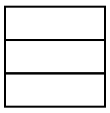 C. 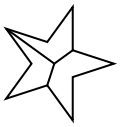 D. 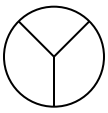

8) A. 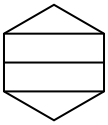 B. 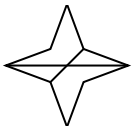 C. 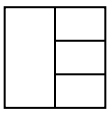 D. 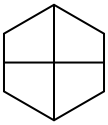

Antworten

1. **B,C**
2. **A,D**
3. **B,D**
4. **A,D**
5. **A,D**
6. **B,D**
7. **B**
8. **D**

1-8	88	75	63	50	38	25	13	0