**Bestimme, welcher Buchstabe die Frage richtig beantwortet.**

**1)** Which 10 × 1 grid is shaded to represent the decimal number that, when added to 0,8, results in a total of 1.00?

A 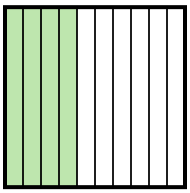
B 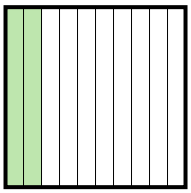
C 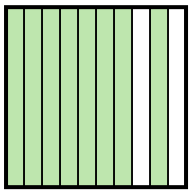
D 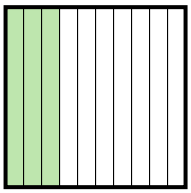

**2)** Which 10 × 10 grid is shaded to represent the decimal number that, when added to 0,69, results in a total of 1.00?

A 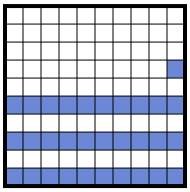
B 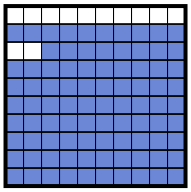
C 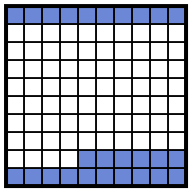
D 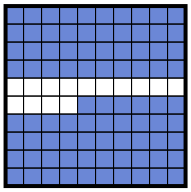

**3)** Which 10 × 10 grid is shaded to represent the decimal number that, when added to 0,06, results in a total of 1.00?

A 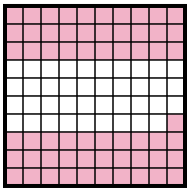
B 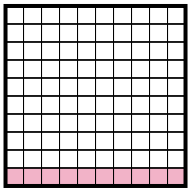
C 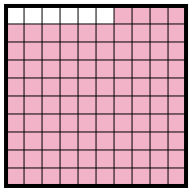
D 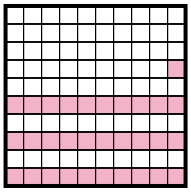

**4)** Which 10 × 10 grid is shaded to represent the decimal number that, when added to 0,16, results in a total of 1.00?

A 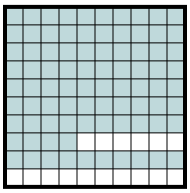
B 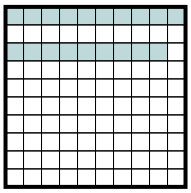
C 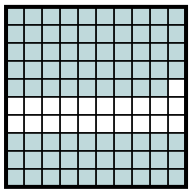
D 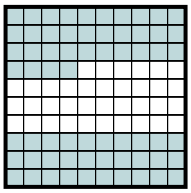

**5)** Which 10 × 1 grid is shaded to represent the decimal number that, when added to 0,1, results in a total of 1.00?

A 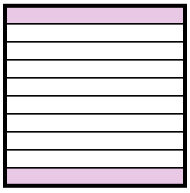
B 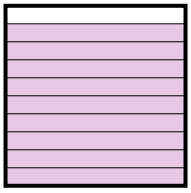
C 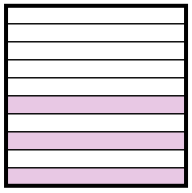
D 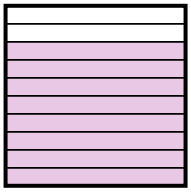

**6)** Which 10 × 10 grid is shaded to represent the decimal number that, when added to 0,14, results in a total of 1.00?

A 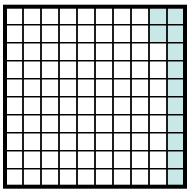
B 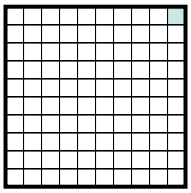
C 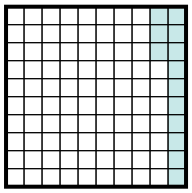
D 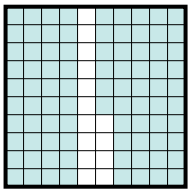

**Antworten**

1. _____
2. _____
3. _____
4. _____
5. _____
6. _____



| 1-6 | 83 | 67 | 50 | 33 | 17 | 0 |
|---|---|---|---|---|---|---|

Hochzählen auf eins

Name: **Lösungsschlüssel**

**Bestimme, welcher Buchstabe die Frage richtig beantwortet.**

**1)** Which 10 × 1 grid is shaded to represent the decimal number that, when added to 0,8, results in a total of 1.00?

A 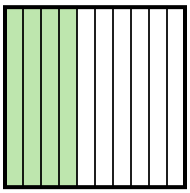
B 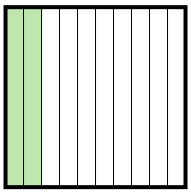
C 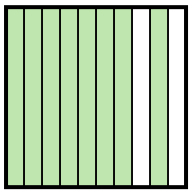
D 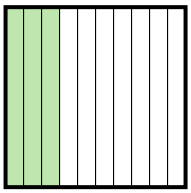

**2)** Which 10 × 10 grid is shaded to represent the decimal number that, when added to 0,69, results in a total of 1.00?

A 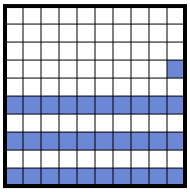
B 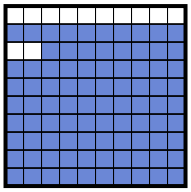
C 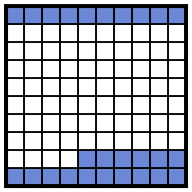
D 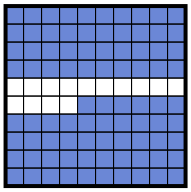

**3)** Which 10 × 10 grid is shaded to represent the decimal number that, when added to 0,06, results in a total of 1.00?

A 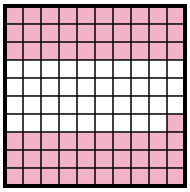
B 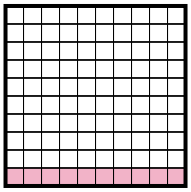
C 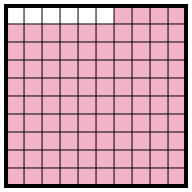
D 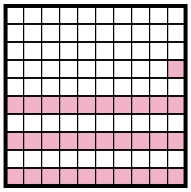

**4)** Which 10 × 10 grid is shaded to represent the decimal number that, when added to 0,16, results in a total of 1.00?

A 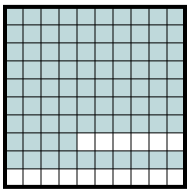
B 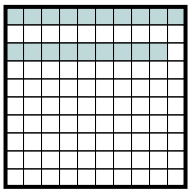
C 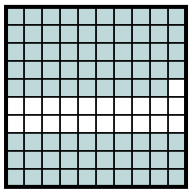
D 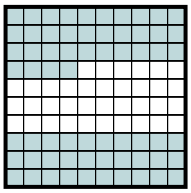

**5)** Which 10 × 1 grid is shaded to represent the decimal number that, when added to 0,1, results in a total of 1.00?

A 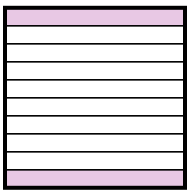
B 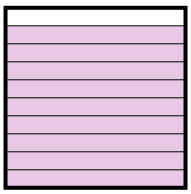
C 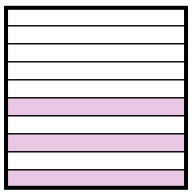
D 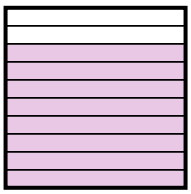

**6)** Which 10 × 10 grid is shaded to represent the decimal number that, when added to 0,14, results in a total of 1.00?

A 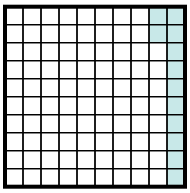
B 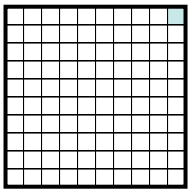
C 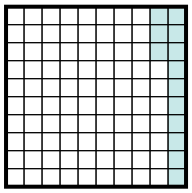
D 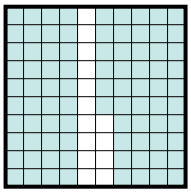

**Antworten**

1. **B**
2. **A**
3. **C**
4. **A**
5. **B**
6. **D**