Bestimme, welcher Buchstabe die Frage richtig beantwortet.

1) Which 10 × 10 grid is shaded to represent the decimal number that, when added to 0,04, results in a total of 1.00?

A 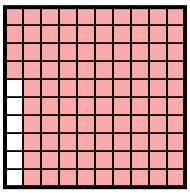 B 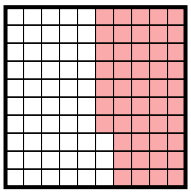 C 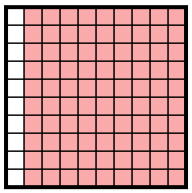 D 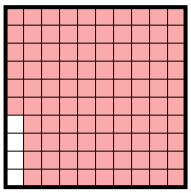

2) Which 10 × 1 grid is shaded to represent the decimal number that, when added to 0,5, results in a total of 1.00?

A 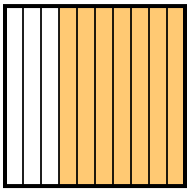 B 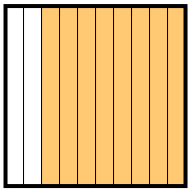 C 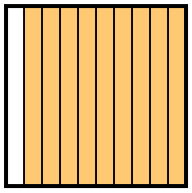 D 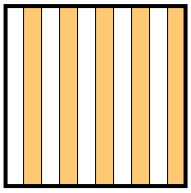

3) Which 10 × 10 grid is shaded to represent the decimal number that, when added to 0,88, results in a total of 1.00?

A 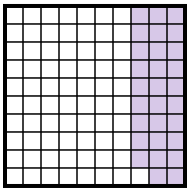 B 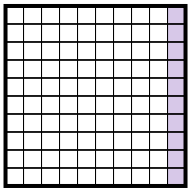 C 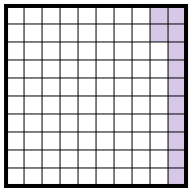 D 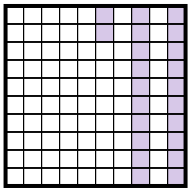

4) Which 10 × 1 grid is shaded to represent the decimal number that, when added to 0,6, results in a total of 1.00?

A 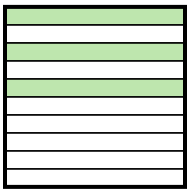 B 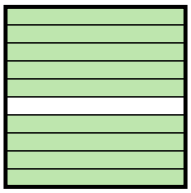 C 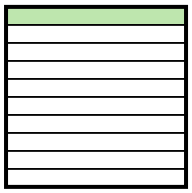 D 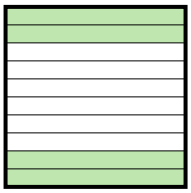

5) Which 10 × 10 grid is shaded to represent the decimal number that, when added to 0,96, results in a total of 1.00?

A 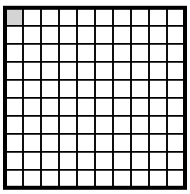 B 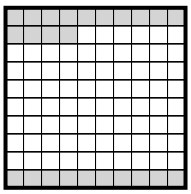 C 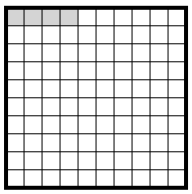 D 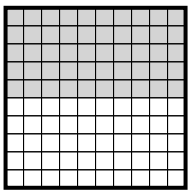

6) Which 10 × 1 grid is shaded to represent the decimal number that, when added to 0,3, results in a total of 1.00?

A 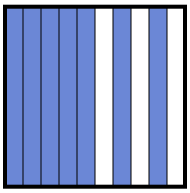 B 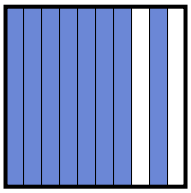 C 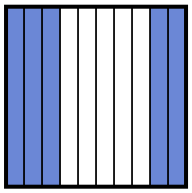 D 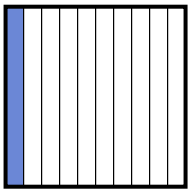

Antworten

1. _____
2. _____
3. _____
4. _____
5. _____
6. _____

1-6	83	67	50	33	17	0

Bestimme, welcher Buchstabe die Frage richtig beantwortet.

1) Which 10 × 10 grid is shaded to represent the decimal number that, when added to 0,04, results in a total of 1.00?

A 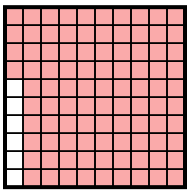 B 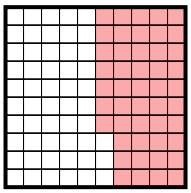 C 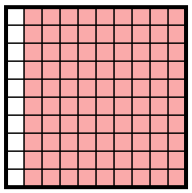 D 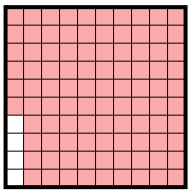

2) Which 10 × 1 grid is shaded to represent the decimal number that, when added to 0,5, results in a total of 1.00?

A 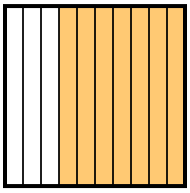 B 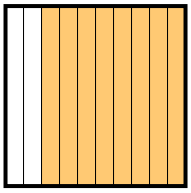 C 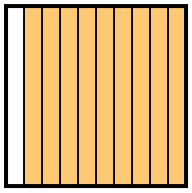 D 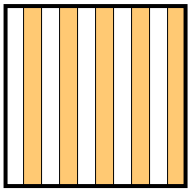

3) Which 10 × 10 grid is shaded to represent the decimal number that, when added to 0,88, results in a total of 1.00?

A 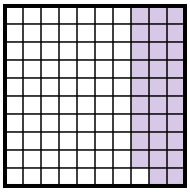 B 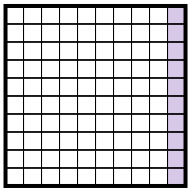 C 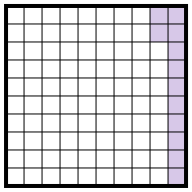 D 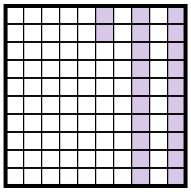

4) Which 10 × 1 grid is shaded to represent the decimal number that, when added to 0,6, results in a total of 1.00?

A 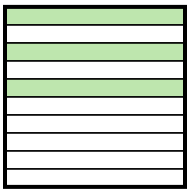 B 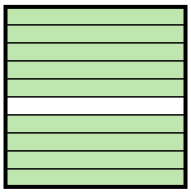 C 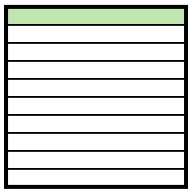 D 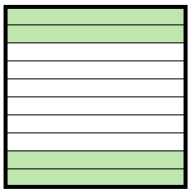

5) Which 10 × 10 grid is shaded to represent the decimal number that, when added to 0,96, results in a total of 1.00?

A 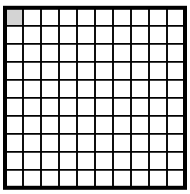 B 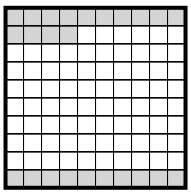 C 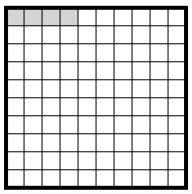 D 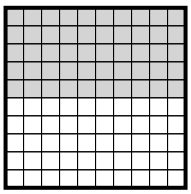

6) Which 10 × 1 grid is shaded to represent the decimal number that, when added to 0,3, results in a total of 1.00?

A 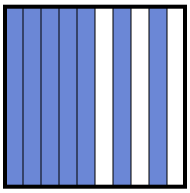 B 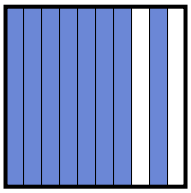 C 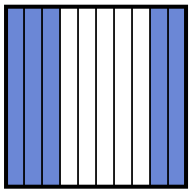 D 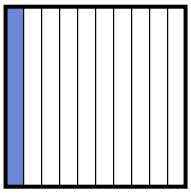

Antworten

1. D
2. D
3. C
4. D
5. C
6. A

1-6	83	67	50	33	17	0