Multiplikationsaufgaben umschreiben

Name:

Stelle fest, wie man die gezeigten Gruppen als eine Multiplikationsaufgabe ausdrücken könnte.

Bsp)

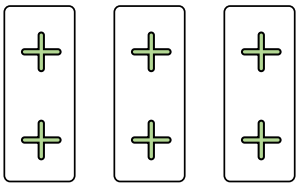

1)

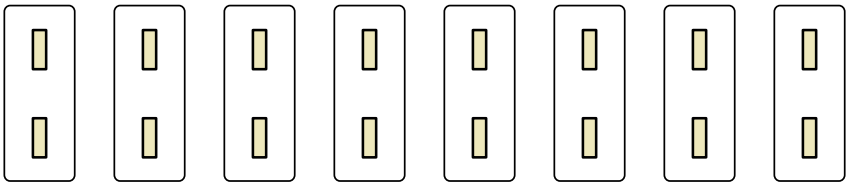

2)

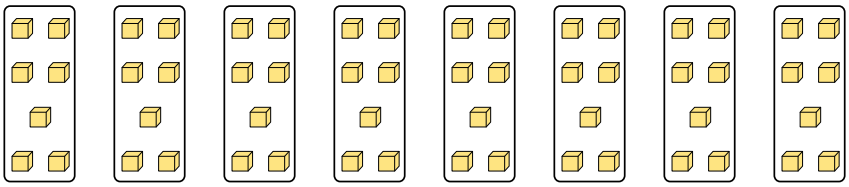

3)

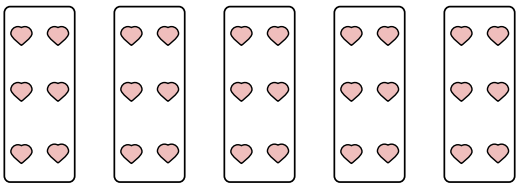

4)

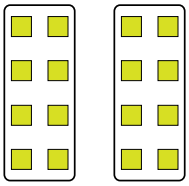

5)

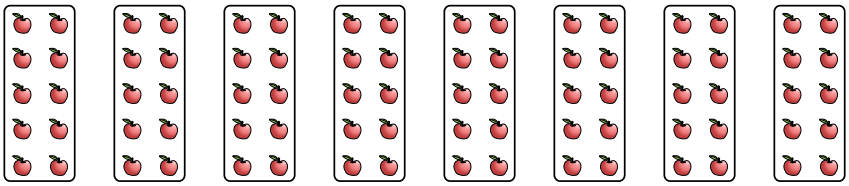

6)

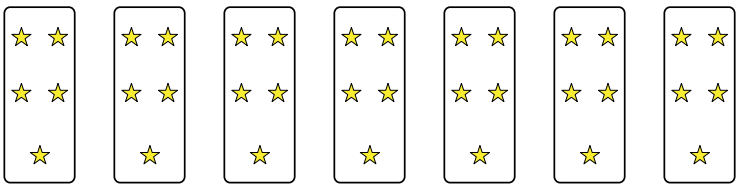

7)

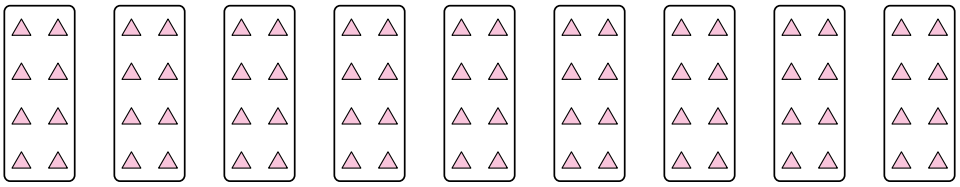

8)

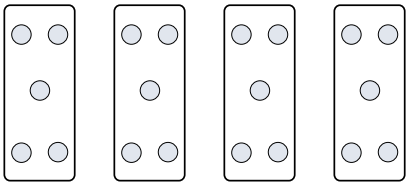

Antworten

Bsp. 3•2=6

1. _____
2. _____
3. _____
4. _____
5. _____
6. _____
7. _____
8. _____

1-8	88	75	63	50	38	25	13	0

Multiplikationsaufgaben umschreiben Name: **Lösungsschlüssel**

Stelle fest, wie man die gezeigten Gruppen als eine Multiplikationsaufgabe ausdrücken könnte.

Bsp)

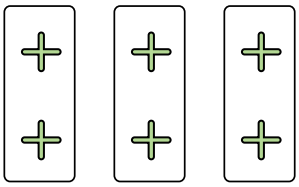

1)

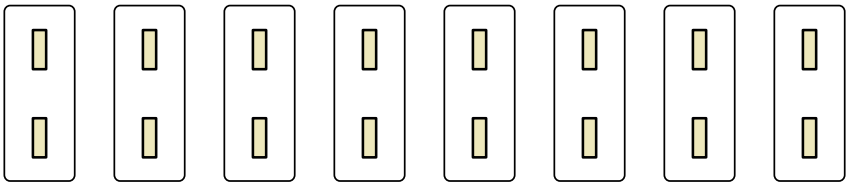

2)

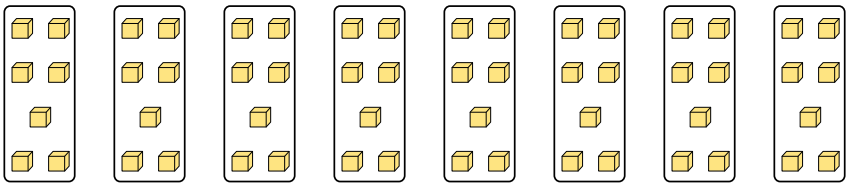

3)

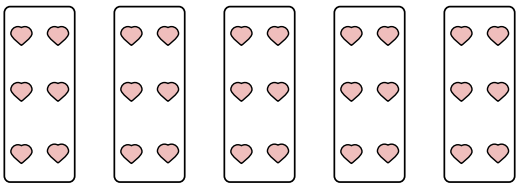

4)

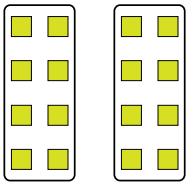

5)

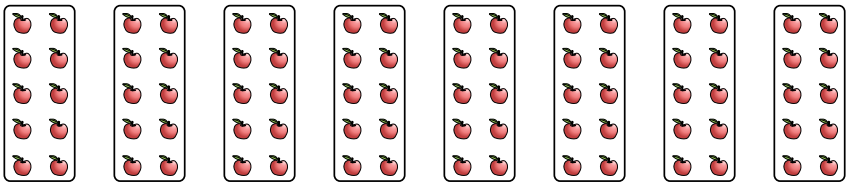

6)

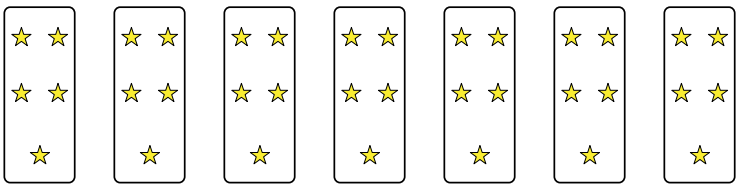

7)

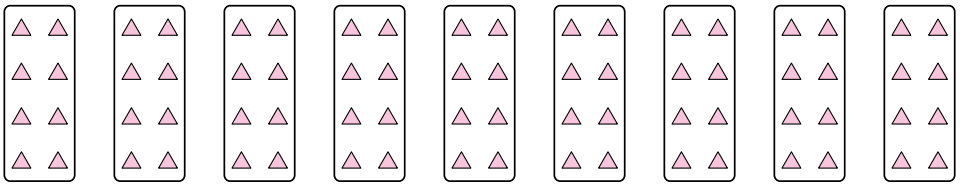

8)

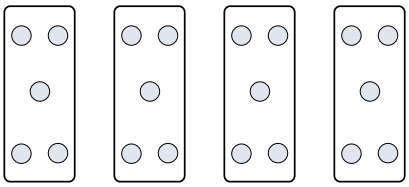

Antworten

Bsp.	3•2=6
1.	8•2=16
2.	8•7=56
3.	5•6=30
4.	2•8=16
5.	8•10=80
6.	7•5=35
7.	9•8=72
8.	4•5=20