# Zählen von Zehnergruppen

Name:

**Bestimme die Anzahl der Zehnergruppe. Dann ermittle die ganze Anzahl der kleinen Blocks.**

**1)**

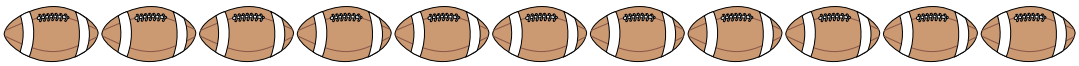

**2)**

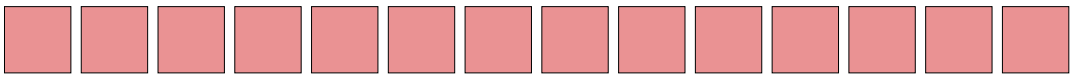

**3)**

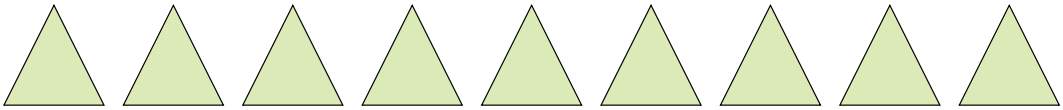

**4)**

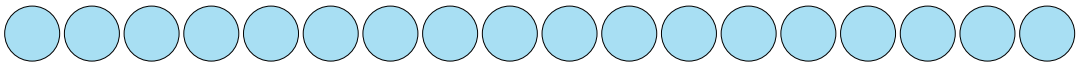

**5)**

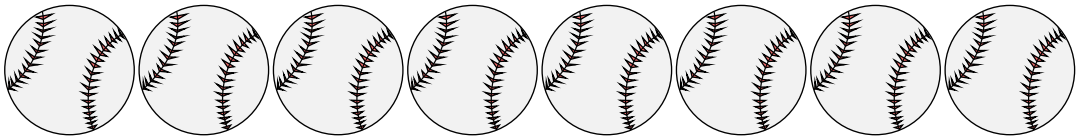

**6)**

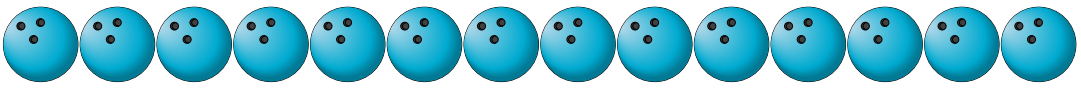

**7)**

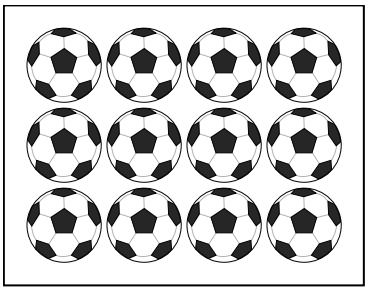

**8)**

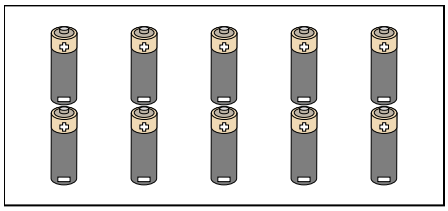

**9)**

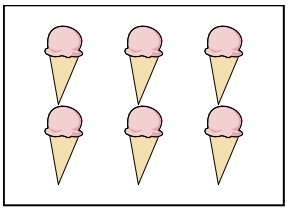

**10)**

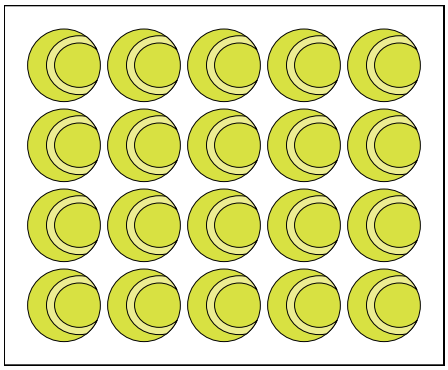

**Antworten**

1. _____
2. _____
3. _____
4. _____
5. _____
6. _____
7. _____
8. _____
9. _____
10. _____

Zählen von Zehnergruppen

Name: **Lösungsschlüssel**

**Bestimme die Anzahl der Zehnergruppe. Dann ermittle die ganze Anzahl der kleinen Blocks.**

1)

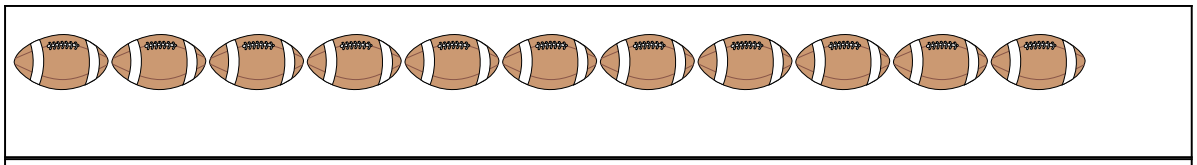

2)

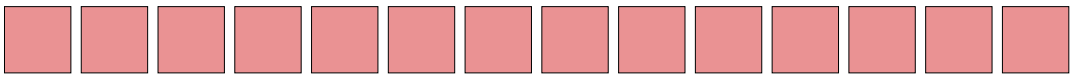

3)

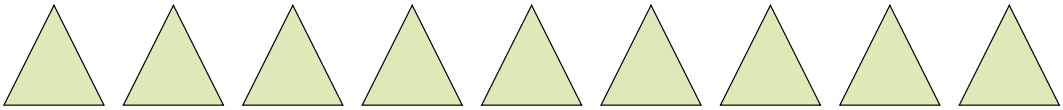

4)

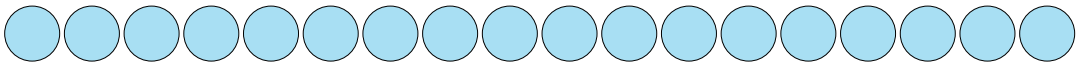

5)

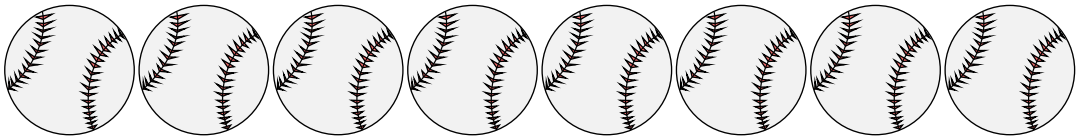

6)

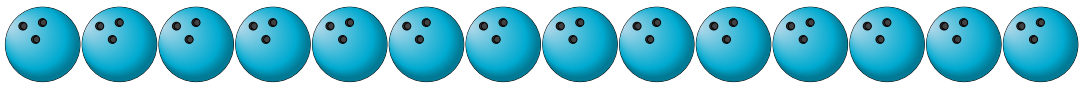

7)

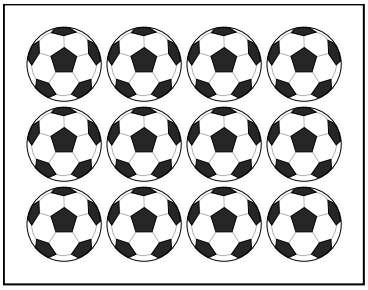

8)

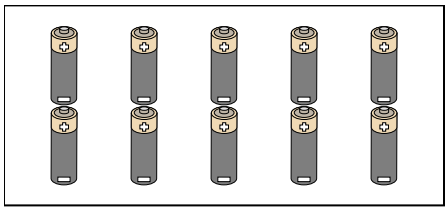

9)

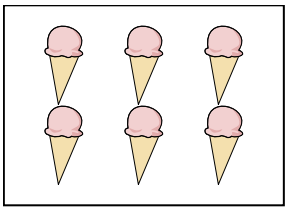

10)

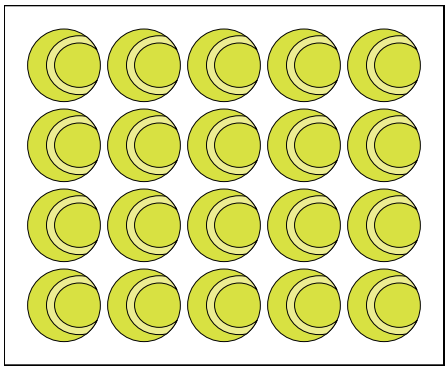

**Antworten**

1. 11
2. 14
3. 9
4. 18
5. 8
6. 14
7. 12
8. 10
9. 6
10. 20