Flächenberechnung mit Fliesen

Name:

Berechne die Flächen, indem du die Rechtecke in Fliesen aufteilst. Die erste Aufgabe zeigt, wie es gemacht wird.

1)

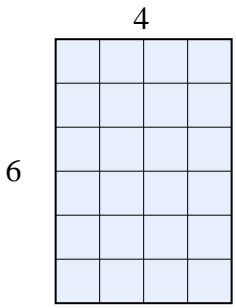

2)

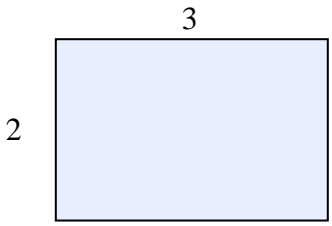

3)

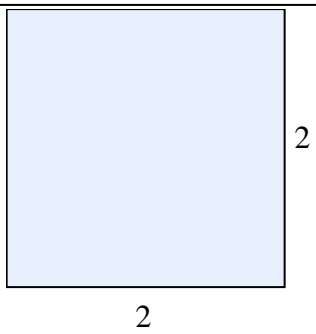

4)

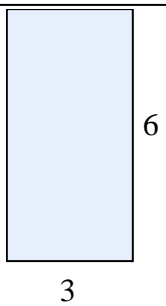

5)

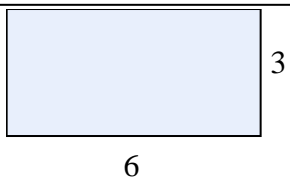

6)

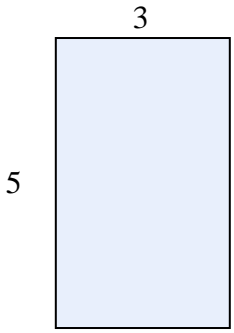

7)

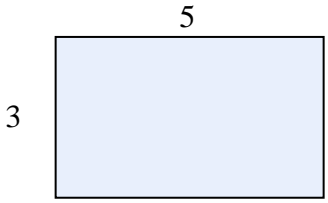

8)

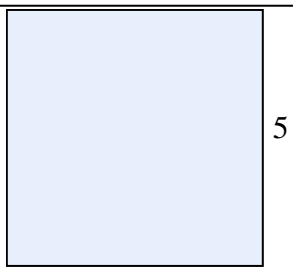

9)

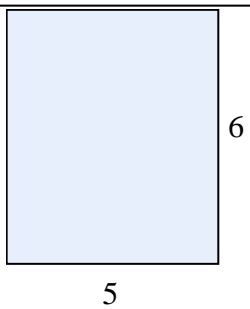

10)

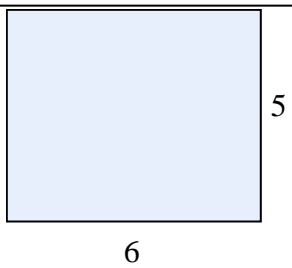

Antworten

1. _____
2. _____
3. _____
4. _____
5. _____
6. _____
7. _____
8. _____
9. _____
10. _____

1-10	90	80	70	60	50	40	30	20	10	0

Flächenberechnung mit Fliesen

Name: **Lösungsschlüssel**

Berechne die Flächen, indem du die Rechtecke in Fliesen aufteilst. Die erste Aufgabe zeigt, wie es gemacht wird.

1)

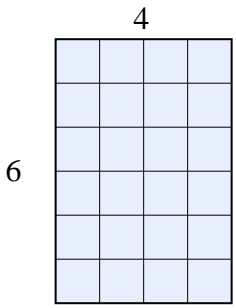

2)

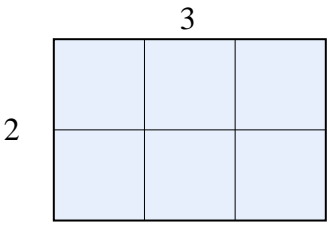

3)

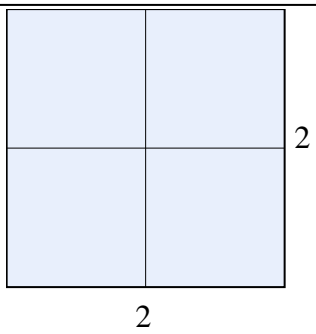

4)

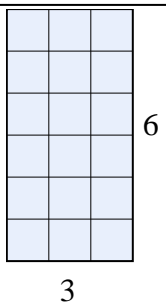

5)

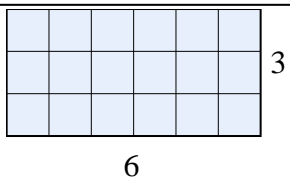

6)

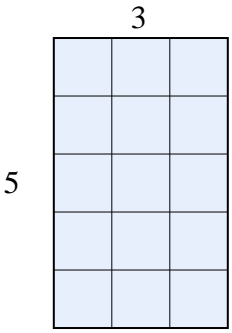

7)

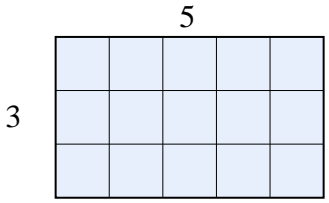

8)

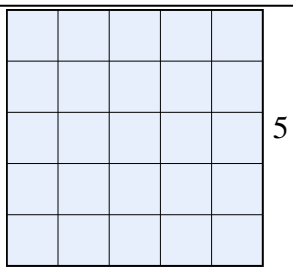

9)

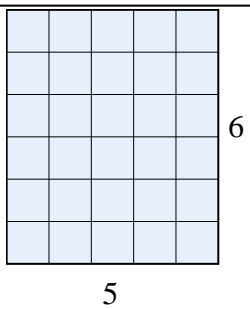

10)

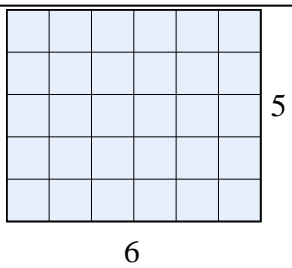

Antworten

1. 24
2. 6
3. 4
4. 18
5. 18
6. 15
7. 15
8. 25
9. 30
10. 30