Flächenberechnung

Name:

Berechne die Fläche der gezeigten Rechtecke.

1)

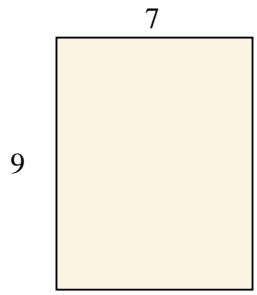

2)

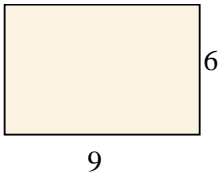

3)

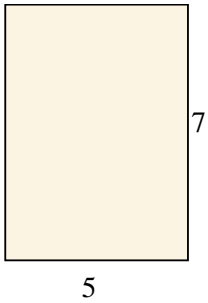

4)

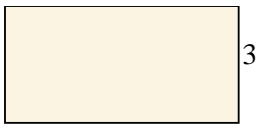

5)

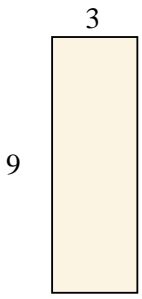

6)

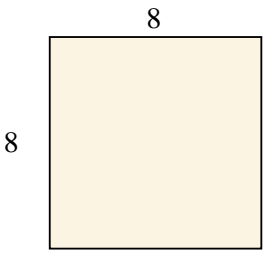

7)

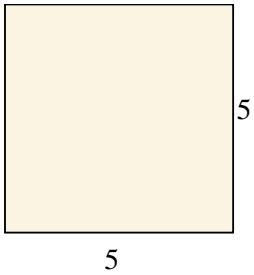

8)

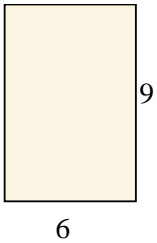

9)

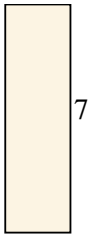

10)

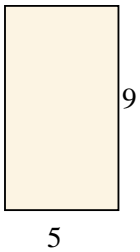

11)

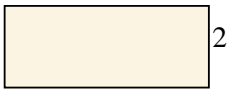

12)

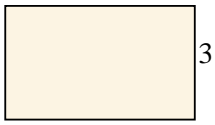

13)

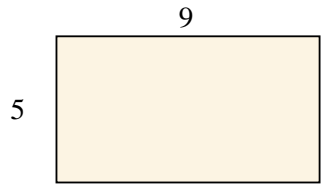

14)

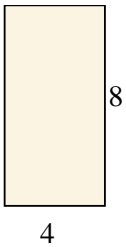

15)

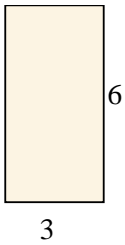

Antworten

1. _____
2. _____
3. _____
4. _____
5. _____
6. _____
7. _____
8. _____
9. _____
10. _____
11. _____
12. _____
13. _____
14. _____
15. _____

1-10	93	87	80	73	67	60	53	47	40	33
11-15	27	20	13	7	0					

Flächenberechnung

Name: **Lösungsschlüssel**

Berechne die Fläche der gezeigten Rechtecke.

1)

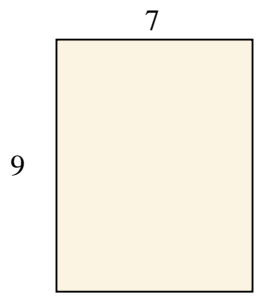

2)

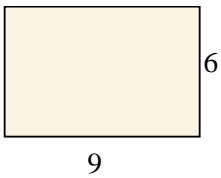

3)

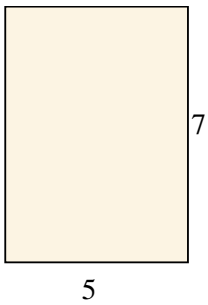

4)

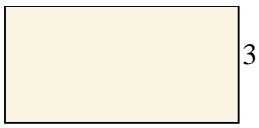

5)

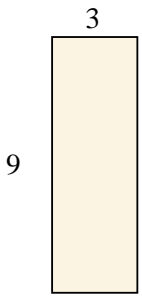

6)

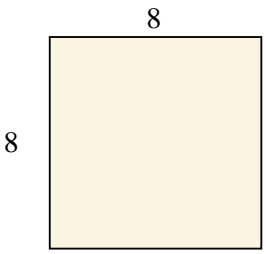

7)

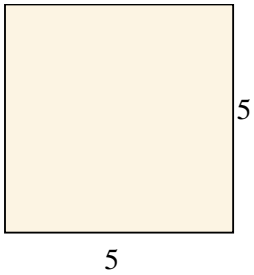

8)

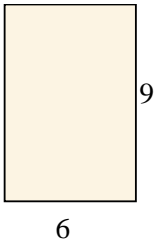

9)

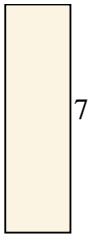

10)

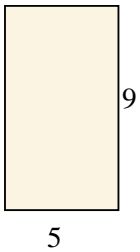

11)

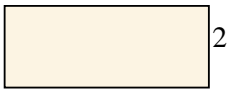

12)

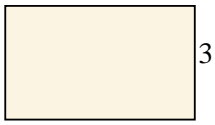

13)

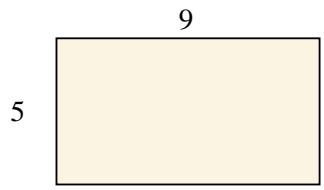

14)

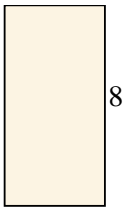

15)

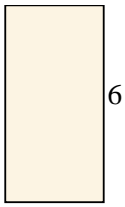

Antworten

1. 63 cm^2
2. 54 cm^2
3. 35 cm^2
4. 18 cm^2
5. 27 cm^2
6. 64 cm^2
7. 25 cm^2
8. 54 cm^2
9. 14 cm^2
10. 45 cm^2
11. 10 cm^2
12. 15 cm^2
13. 45 cm^2
14. 32 cm^2
15. 18 cm^2

1-10	93	87	80	73	67	60	53	47	40	33
11-15	27	20	13	7	0					